Farmer Fan's Farm

I can solve problems about capacity and volume.

Colour the right amount of water in each jug to give Farmer Fan's animals a drink.

sheep	cow	chicken	pig	horse
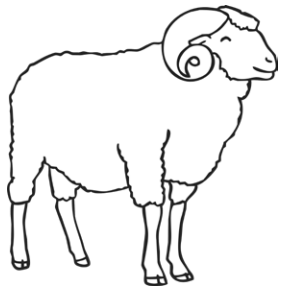	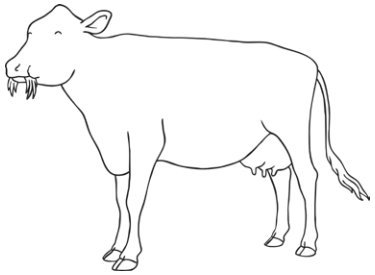	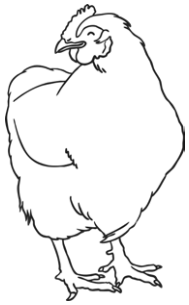	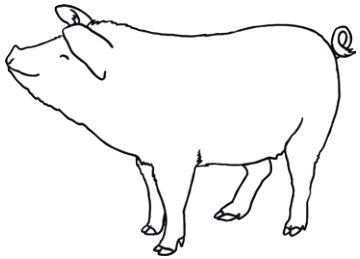	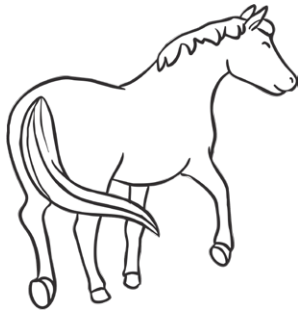
2 units	4 units	1 unit	3 units	5 units
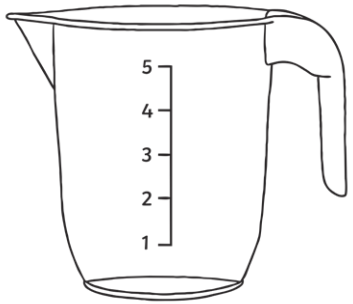	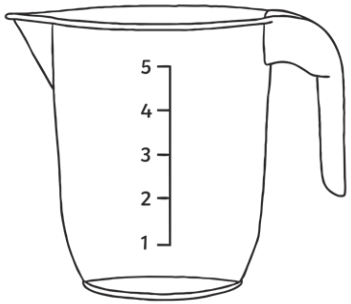	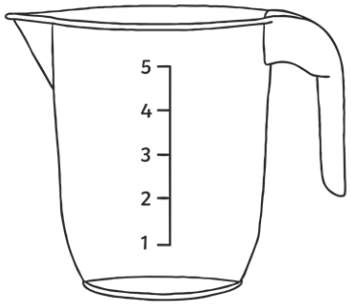	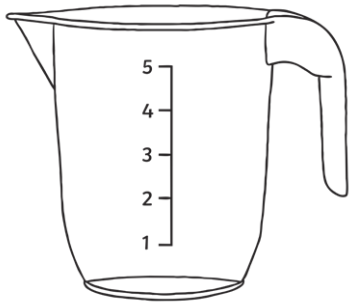	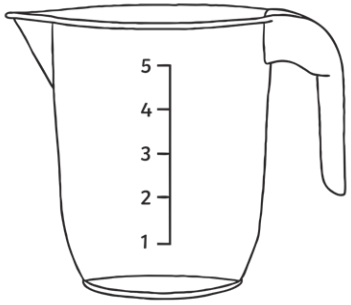

Finish these sentences:

The _____ drinks the most water. The _____ drinks the least water.

Farmer Fan's Farm **Answers**

I can solve problems about capacity and volume.

Colour the right amount of water in each jug to give Farmer Fan's animals a drink.

sheep	cow	chicken	pig	horse
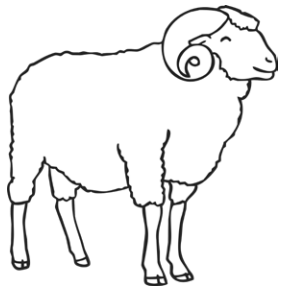	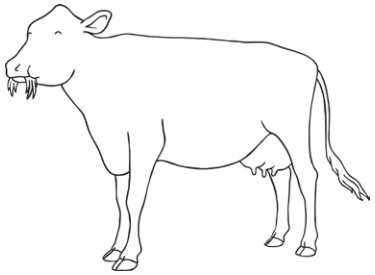	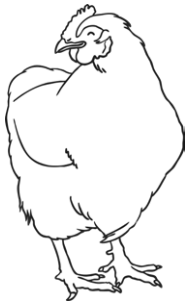	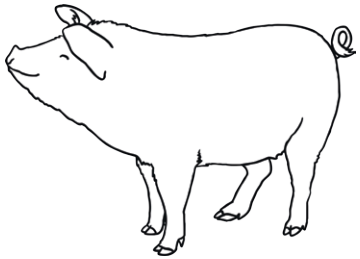	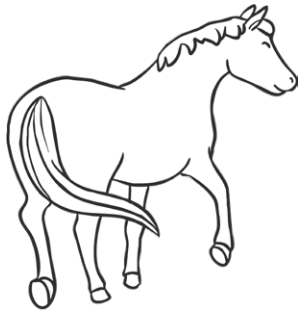
2 units	4 units	1 unit	3 units	5 units
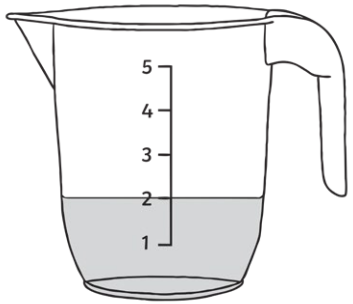	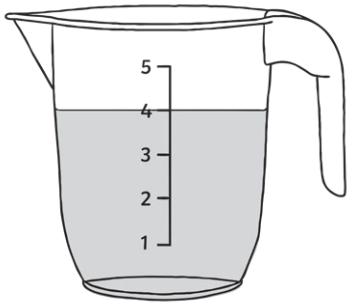	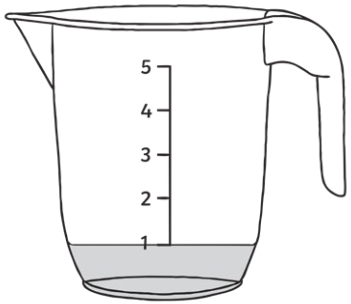	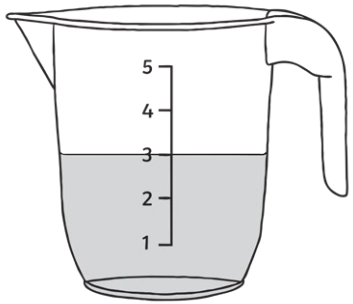	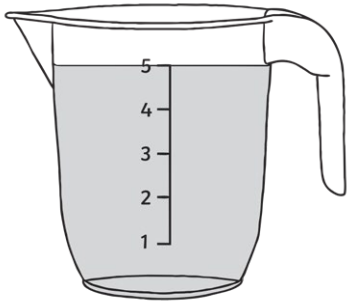

Finish these sentences:

The **horse** drinks the most water. The **chicken** drinks the least water.