Think together

1

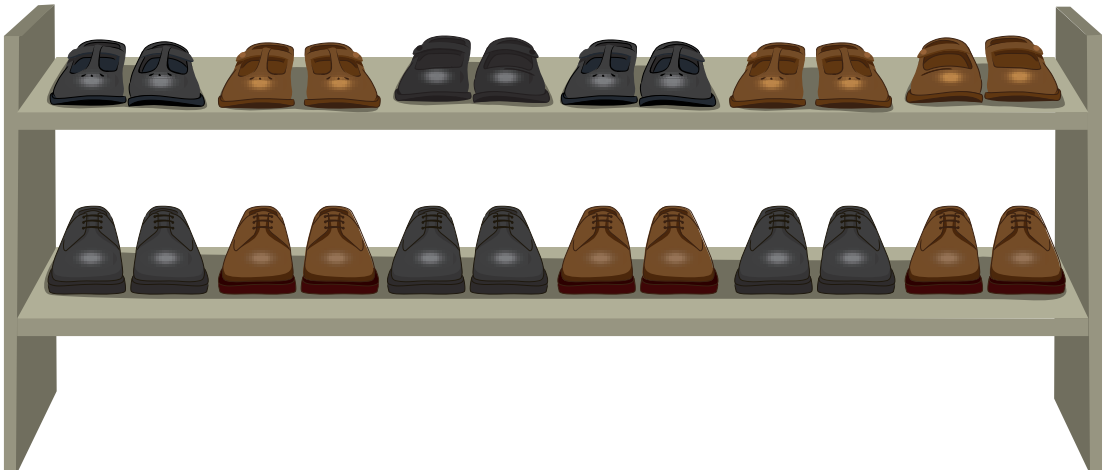

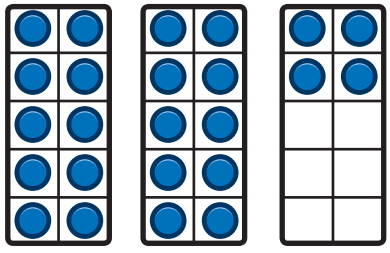

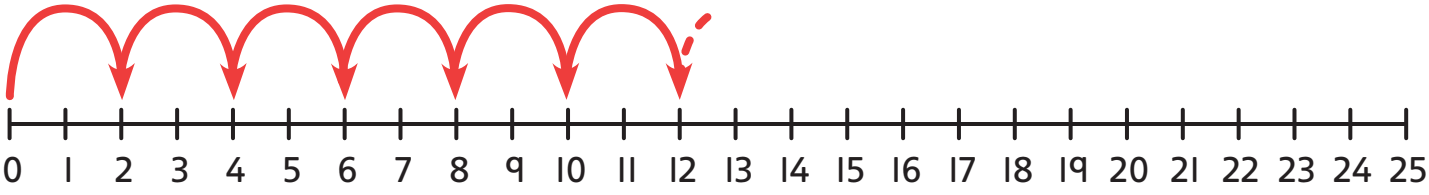

There are 12 pairs of shoes.

How many shoes are there in total?

There are ☐ shoes in total.

© Pearson Education Ltd 2017

2

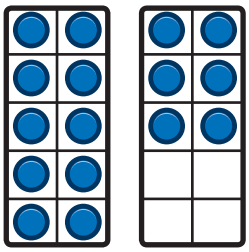

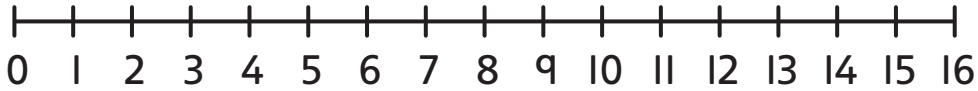

There are 16 shoes. How many pairs are there?

There are ☐ pairs of shoes.

CHALLENGE

3

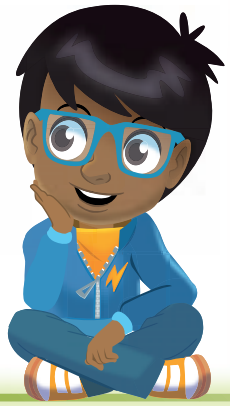

Complete each number track.

a)

16	18		22		26	28		32

b)

	30	32			38		42	

c)

40			34	32		28

I can see all these numbers end in 0, 2, 4, 6 or 8. Is this always true?

© Pearson Education Ltd 2017

→ Practice book 1B p73

➜ Textbook 1B p100

Counting in 2s

1 How many 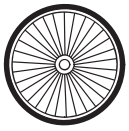 are there?

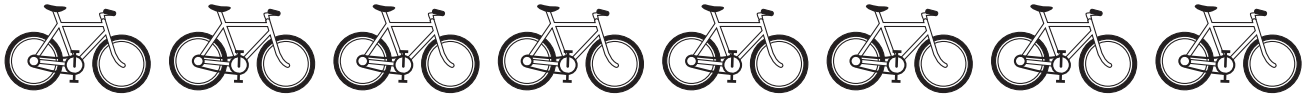

There are ☐ 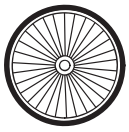 .

2 Complete the 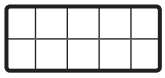 and write which numbers come next.

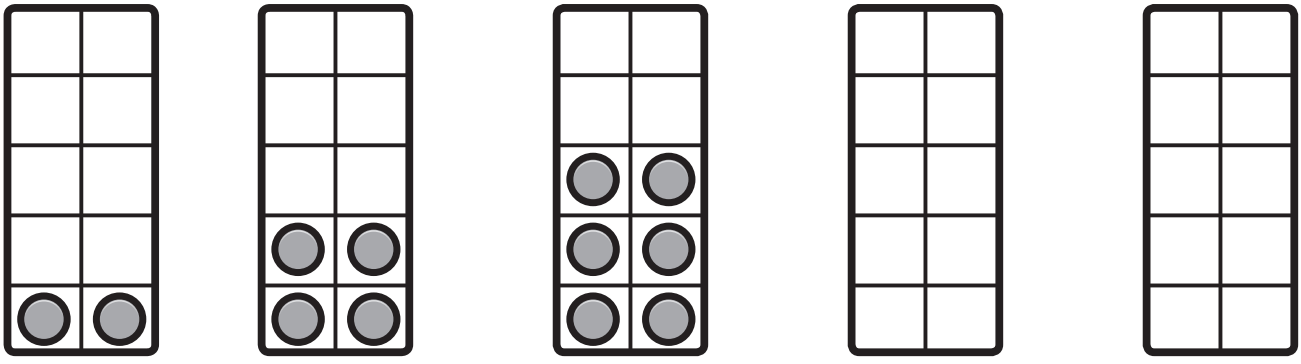

2 4 6 ☐ ☐

© Pearson Education Ltd 2017